Stage 1 Fractions of shape

$\frac{1}{2}$

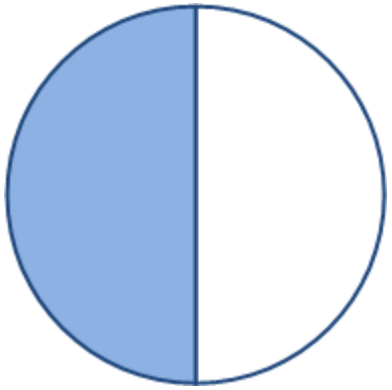

$\frac{1}{4}$

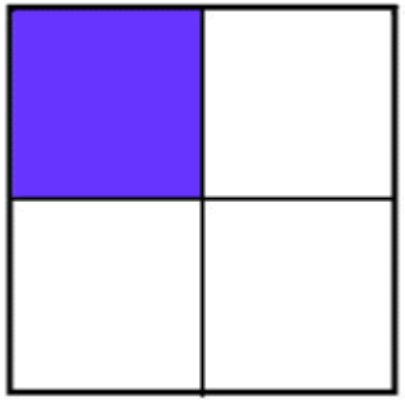

$\frac{3}{4}$

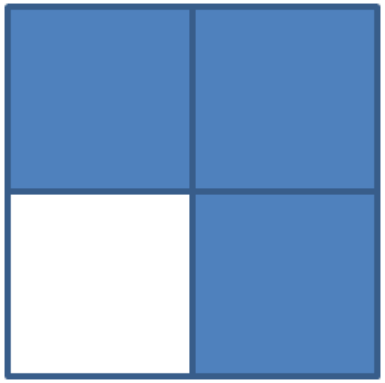

Stage 2a Grouping objects

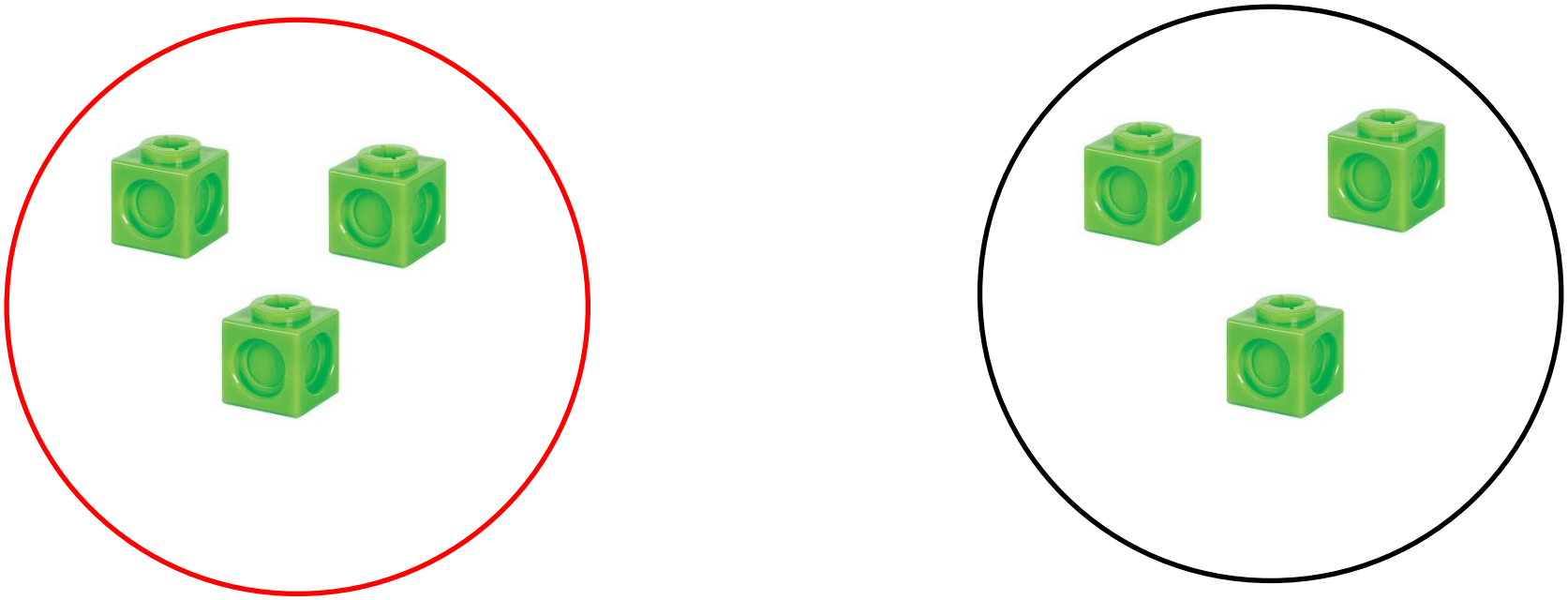

$\frac{1}{2}$ of 6 = 3

Stage 2b Grouping using jottings

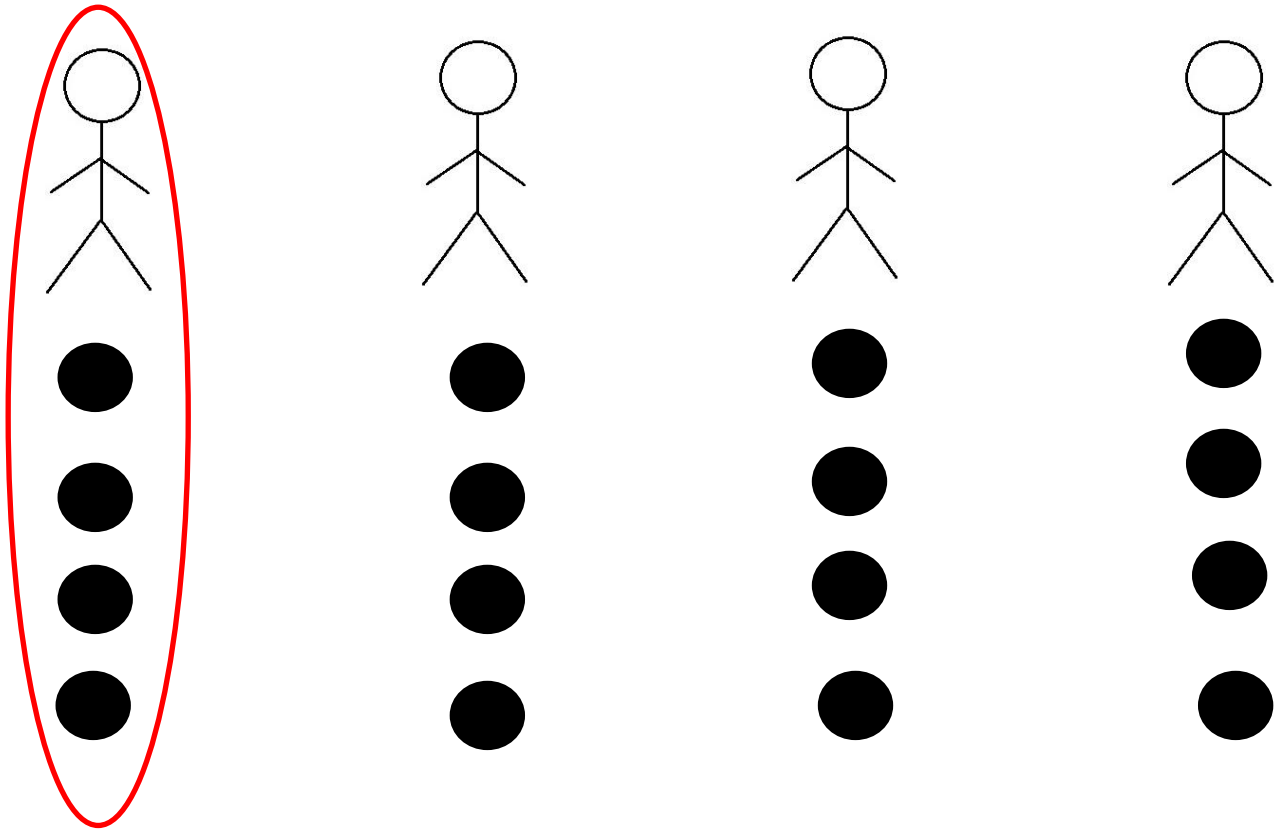

$\frac{1}{4}$ of 16 = 4

Stage 3 Number Line

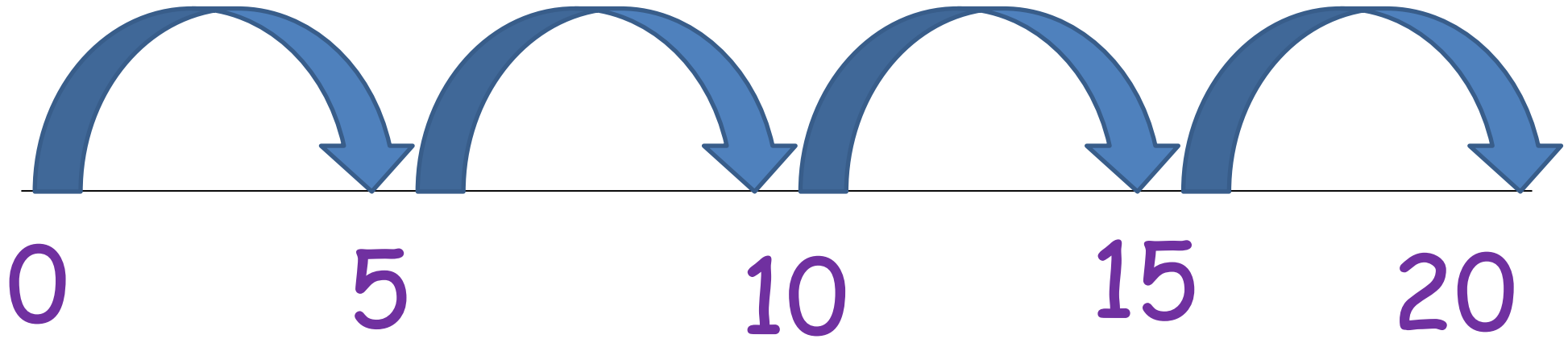

$\frac{1}{5}$ of 20 = 4

<u>Stage 4a</u> Fraction of a number

$$\frac{1}{5} \text{ of } 15 = 3$$

(1) $15 \div 5 = 3$

(2) $3 \times 1 = 3$

<u>Stage 4b</u> Fraction of a number

$$\frac{3}{5} \text{ of } 15 = 9$$

(1) $15 \div 5 = 3$

(2) $3 \times 3 = 9$